MEASURING CAPACITY OF CONTAINERS

How many of each of the containers below do you predict it will take to fill a **one liter container** with water? Write your *prediction* in the second column of the chart. Write the *actual* number of containers it took to fill the one liter container in the third column of the chart.

Containers	Prediction	Actual
Medicine Cup 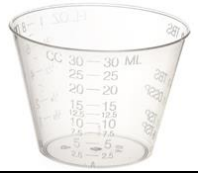		
Pin Box 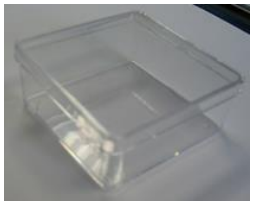		
Vial 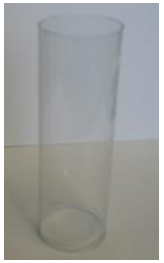		
Paper Cup 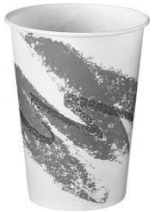		